Name: _____

# Multiplication Word Problems

**a.**

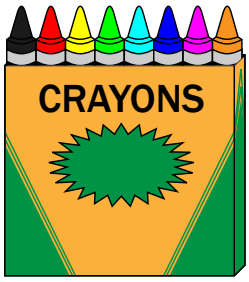


Jacob bought 6 packs of crayons. How many crayons does he have in all?

_____ x _____ = _____

**b.**

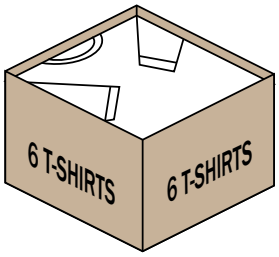


The store has 9 boxes of t-shirts. How many t-shirts do they have altogether?

_____ x _____ = _____

**c.**

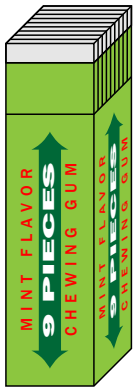


Jennifer has 8 packs of gum. How many sticks of gum does she have in all?

**d.**

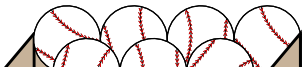

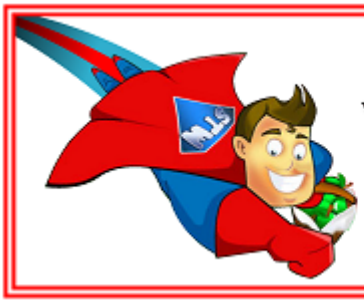

Coach Johnson bought 7 boxes of baseballs. How many baseballs does he

_____ = _____

~PREVIEW~

Please log in or register to download the printable version of this worksheet.


**e.**

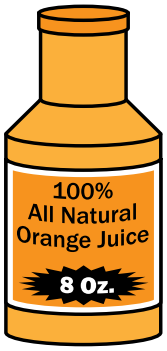


Marcus bought 7 bottles of orange juice. How many total ounces does he have?

_____ x _____ = _____

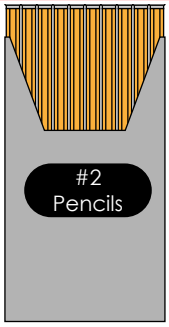


Mrs. Janice bought 10 boxes of pencils for her class. How many pencils does she have in all?

_____ x _____ = _____

**g.**

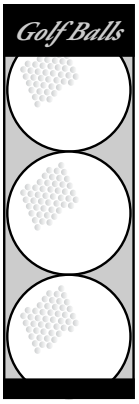


Chris buys 8 packs of golf balls. How many golf balls does he have altogether?

_____ x _____ = _____

★

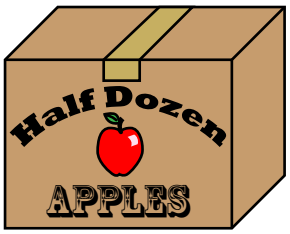


Carla has 5 boxes of apples. How many total apples does she have?

_____ x _____ = _____

ANSWER KEY

# Multiplication Word Problems

**a.**

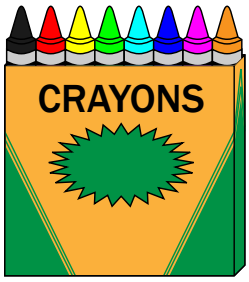


Jacob bought 6 packs of crayons. How many crayons does he have in all?

6 x 8 = 48

**b.**

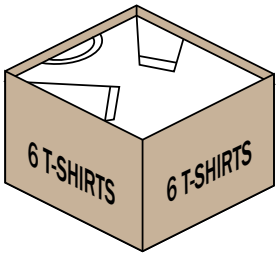


The store has 9 boxes of t-shirts. How many t-shirts do they have altogether?

9 x 6 = 54

**c.**

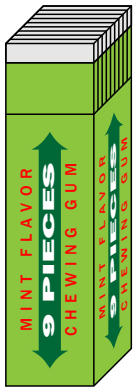


Jennifer has 8 packs of gum. How many sticks of gum does

**d.**

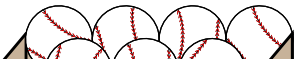

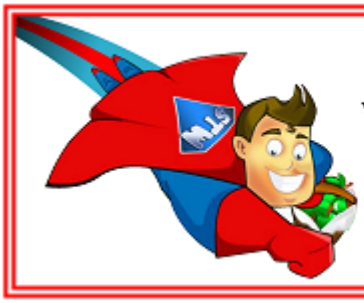

Coach Johnson bought 7 boxes of baseballs. How

alls does he

= 49

~PREVIEW~

Please log in or register to download the printable version of this worksheet.


**e.**

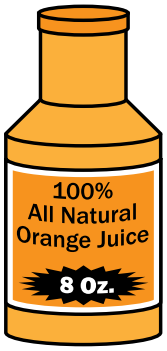


Marcus bought 7 bottles of orange juice. How many total ounces does he have?

7 x 8 = 56

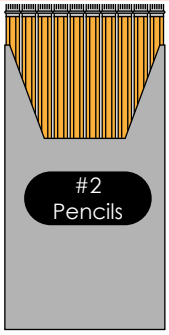


Mrs. Janice bought 10 boxes of pencils for her class. How many pencils does she have in all?

10 x 10 = 100

**g.**

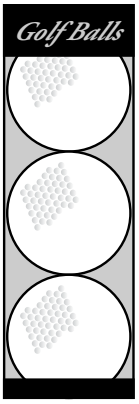


Chris buys 8 packs of golf balls. How many golf balls does he have altogether?

8 x 3 = 24

★

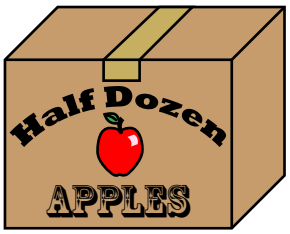


Carla has 5 boxes of apples. How many total apples does she have?

5 x 6 = 30